Pangalan _____ Petsa _____ Marka _____

Pagbilang

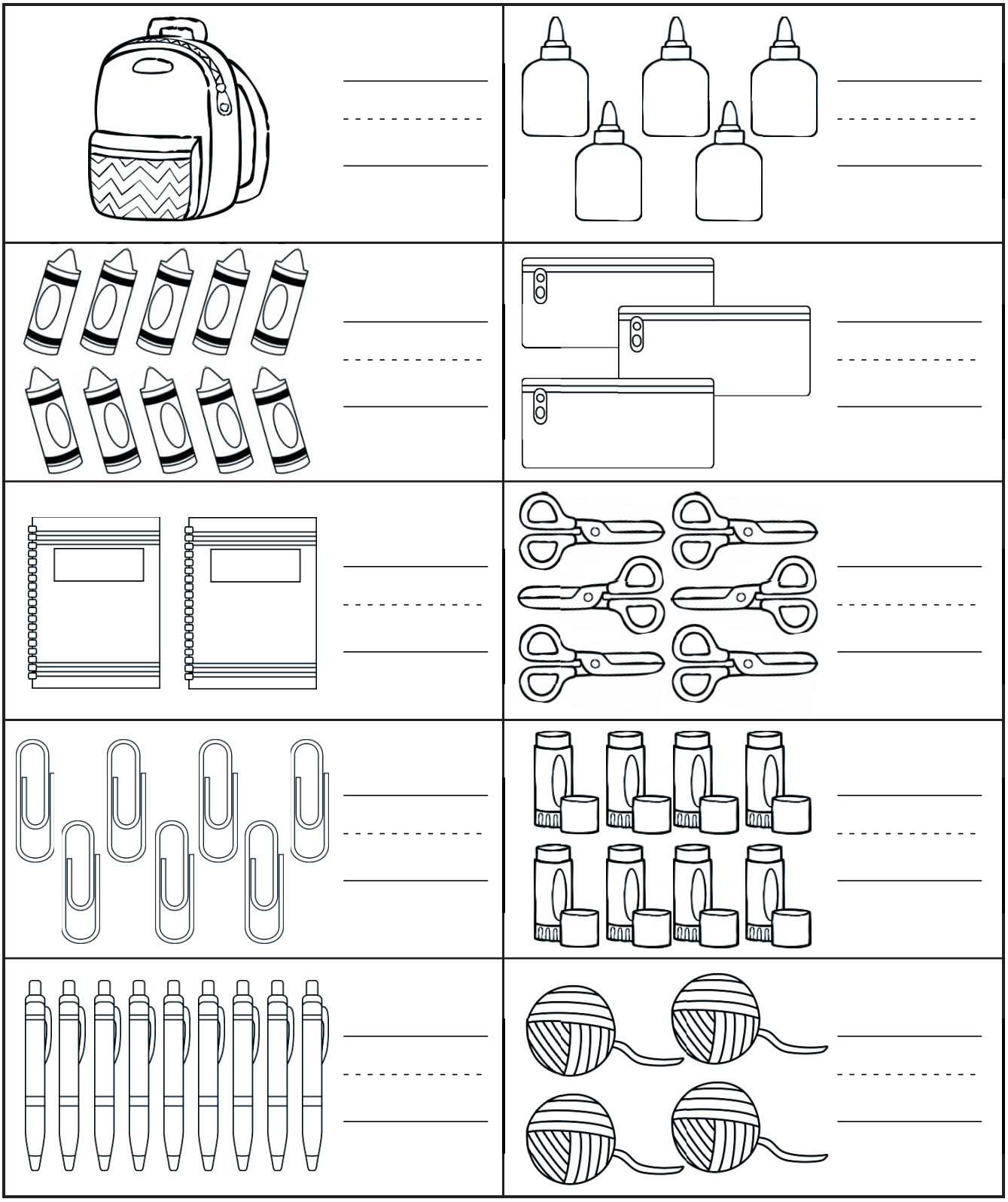

Bilangin ang mga bagay sa loob ng kahon. Isulat ang bilang sa linya.

©2016 samutsamot.com
Clip art from www.littleredstreehouse.com, www.teacherkarma.com, and www.stickyfootstudio.com