Pangalan _____ Petsa _____ Marka _____

Pagbilang

Bilugan ang tamang bilang ng mga bagay sa bawat larawan.

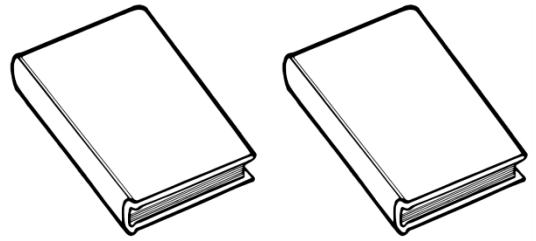

1 2 3

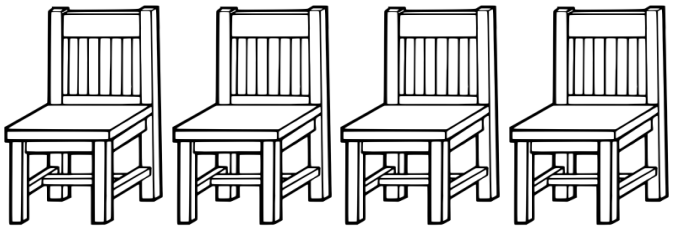

5 8 4

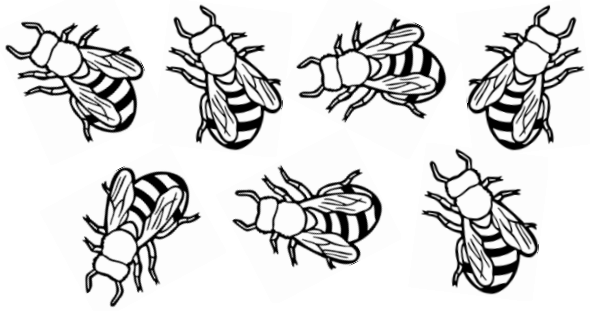

6 7 9

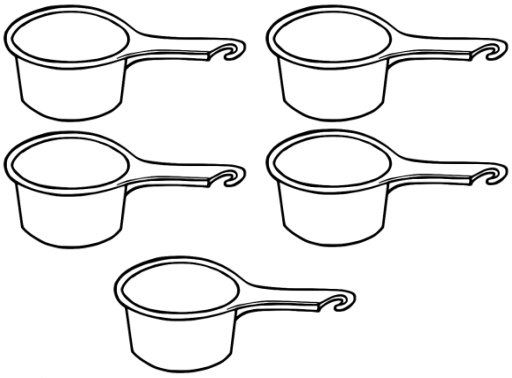

3 4 5

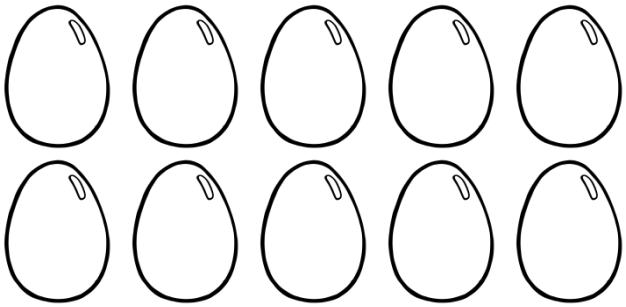

10 11 12

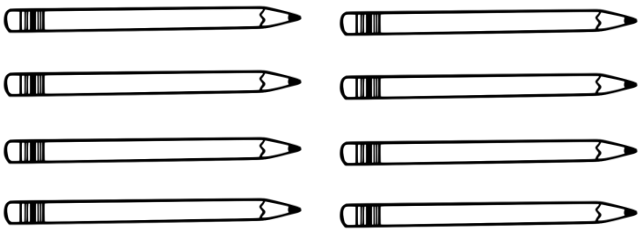

8 10 12

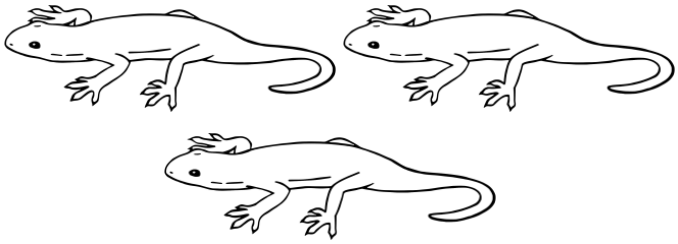

9 3 7

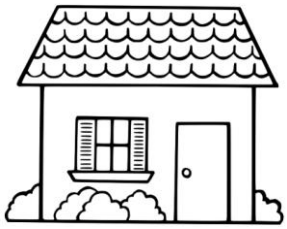

1 4 6

© 2013 Pia Noche

Pangalan _____ Petsa _____ Marka _____

Pagbilang

Bilugan ang tamang bilang ng mga bagay sa bawat larawan.

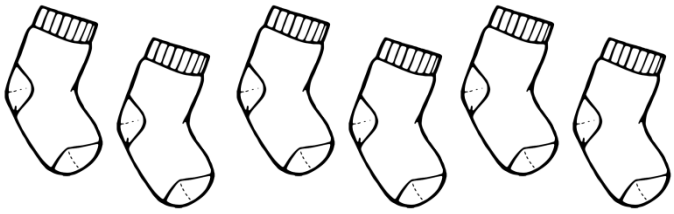

5 6 7

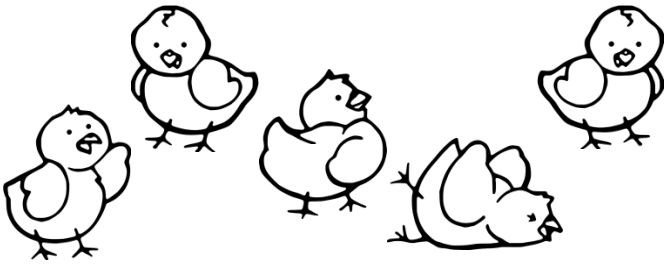

4 2 5

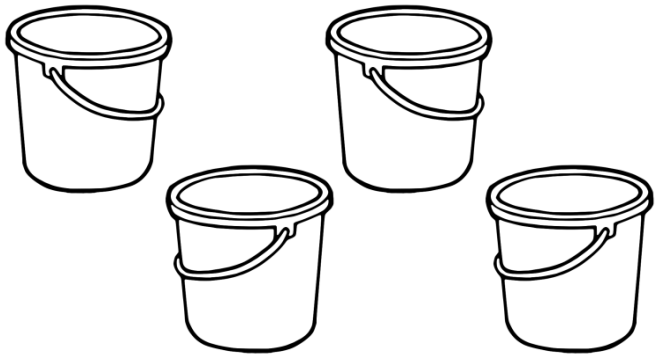

3 5 4

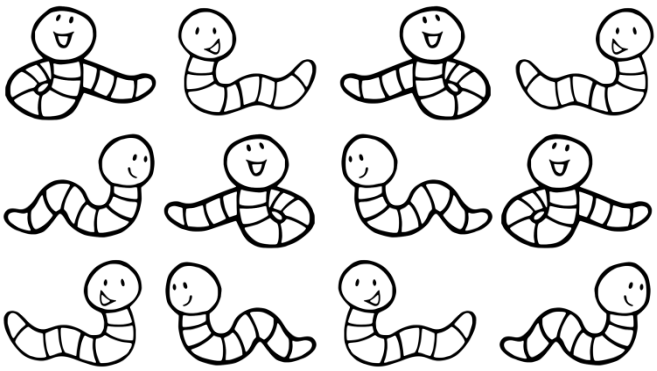

10 12 11

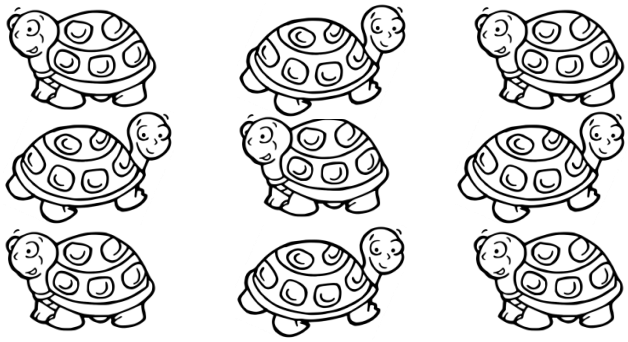

11 6 9

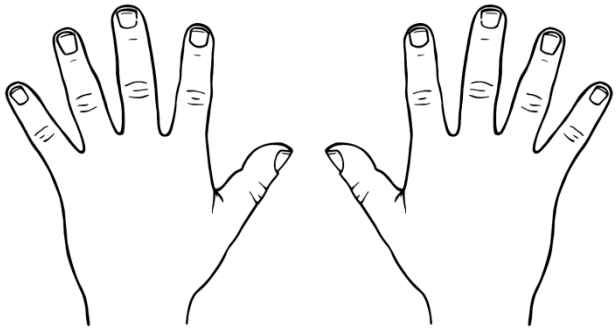

9 10 11

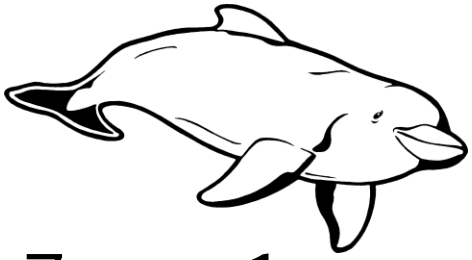

7 1 4

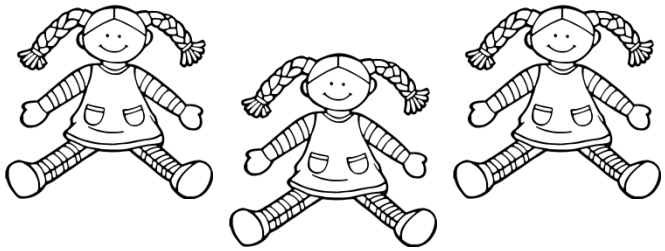

3 2 5

© 2013 Pia Noche