Pangalan _____ Petsa _____

Pagbilang

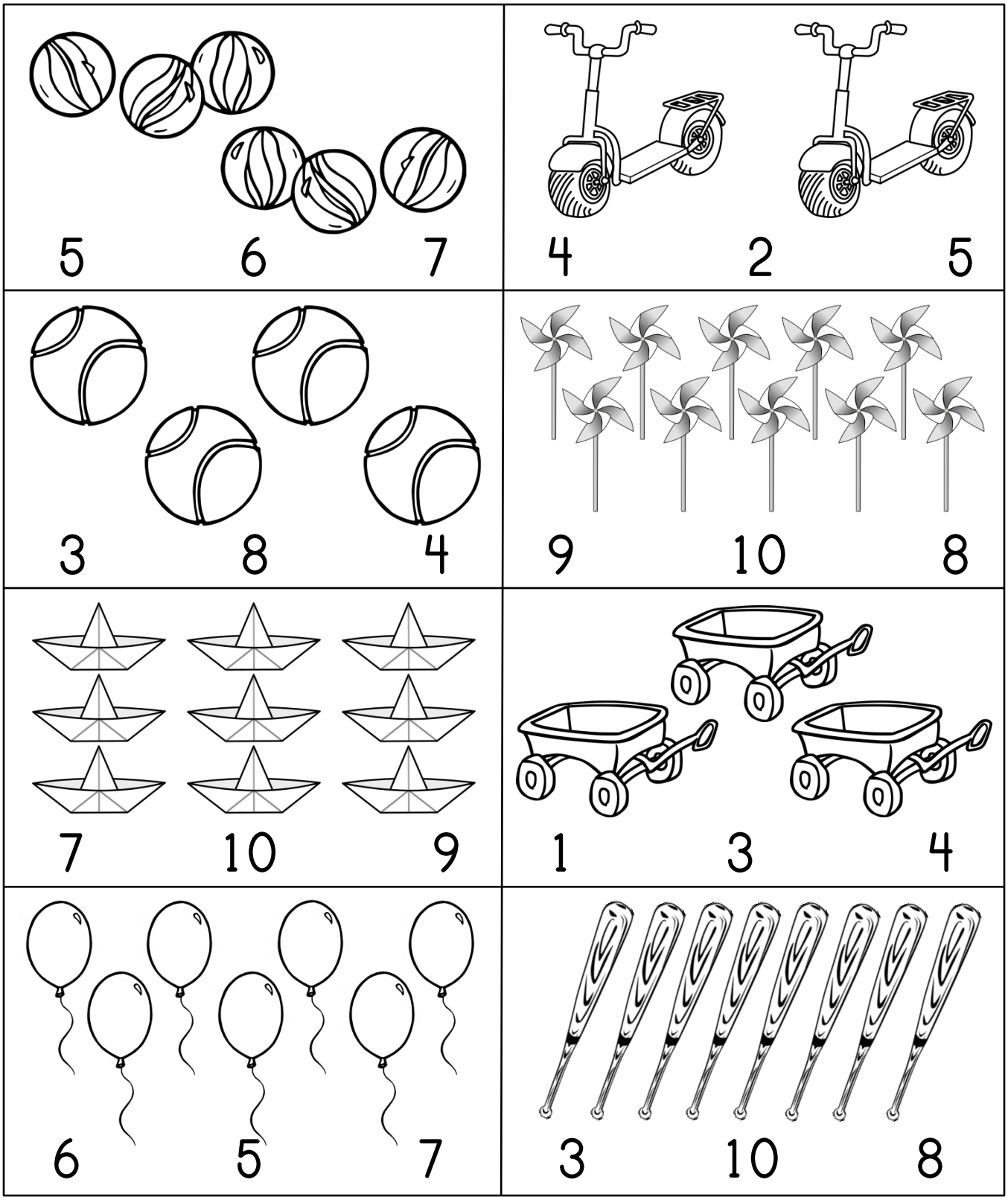

Bilugan ang tamang bilang ng mga laruan.

© 2016 Pia Noche